CAPS

JUST NUMBERS

INGRID DU TOIT

WEEKLY EXERCISES FOR GRADE 1

Term 1 ▶ 1 – 13

Term 2 ▶▶ 14 – 26

Term 3 ▶▶▶ 27 – 39

Term 4 ▶▶▶▶ 40 – 52

ISBN: 978-1-928336-24-2 info@abcbooks.co.za www.abcbooks.co.za

Notes:

- The answers in the middle of the book can be removed.
- A 100 number chart is included in the middle of the book before the answers.
- Use concrete objects to assist, if the learner finds the sums too difficult.

Free worksheets at
www.abcmathsandscience.co.za

Copyright © 2018. All rights reserved. No part of this publication may be reproduced by any means without the prior written permission of the author.

ISBN: 978-1-928336-24-2 info@abcbooks.co.za www.abcbooks.co.za

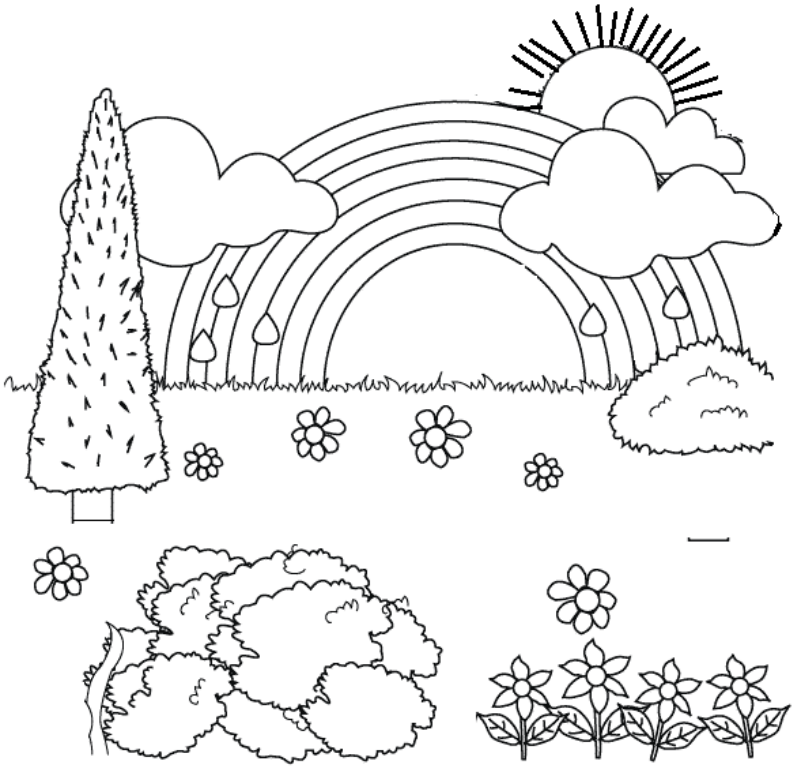

Circle how many.

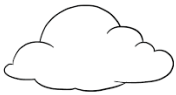 2 3 4 5	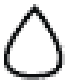 2 3 4 5
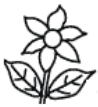 3 4 5 6	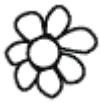 3 4 5 6

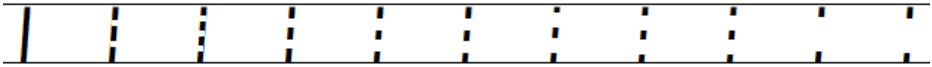

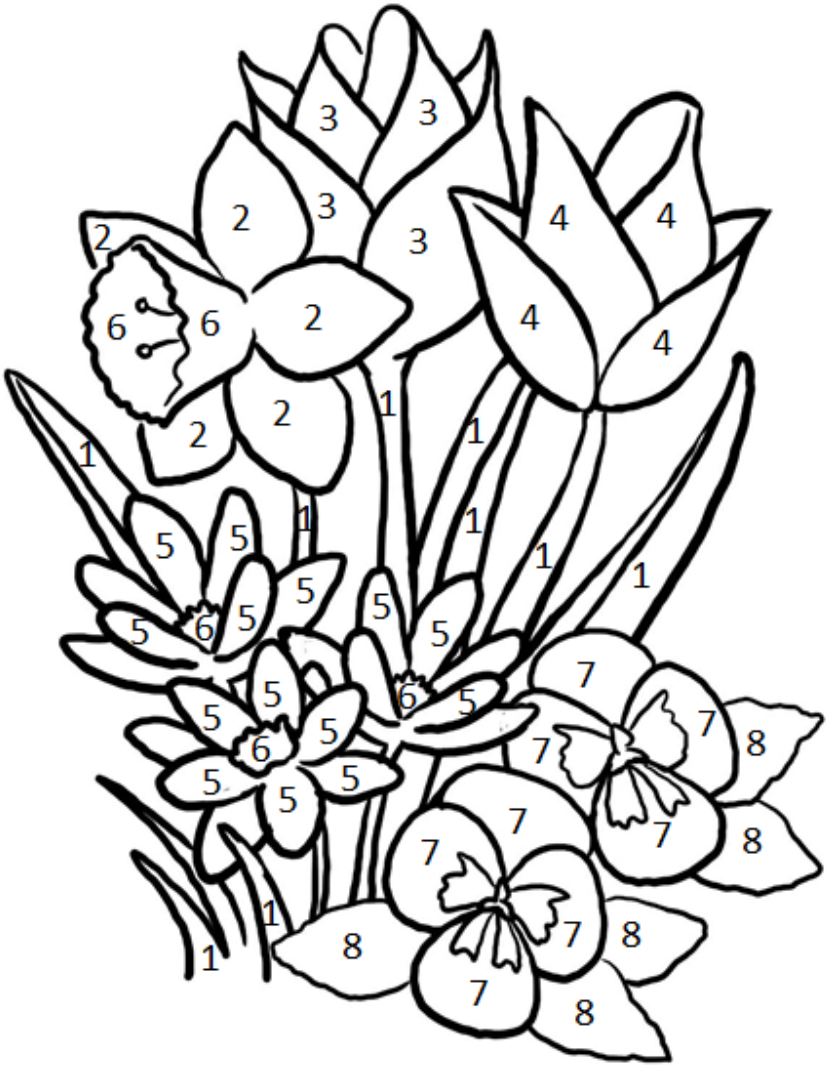

Colour by number.

1	3	5	7
2	4	6	8

Count the fingers and circle.

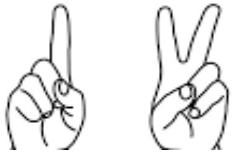 2 (3) 4 5	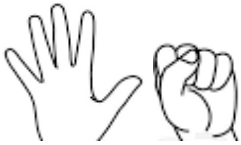 2 3 4 5
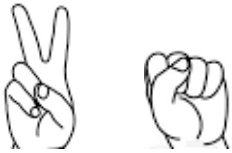 2 3 4 5	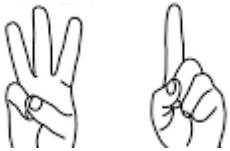 2 3 4 5
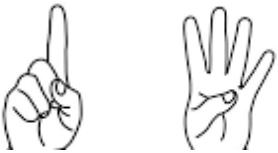 3 4 5 6	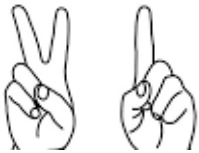 3 4 5 6
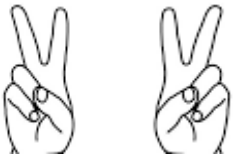 3 4 5 6	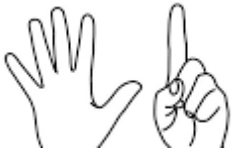 3 4 5 6
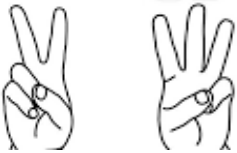 3 4 5 6	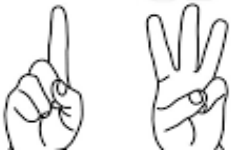 3 4 5 6

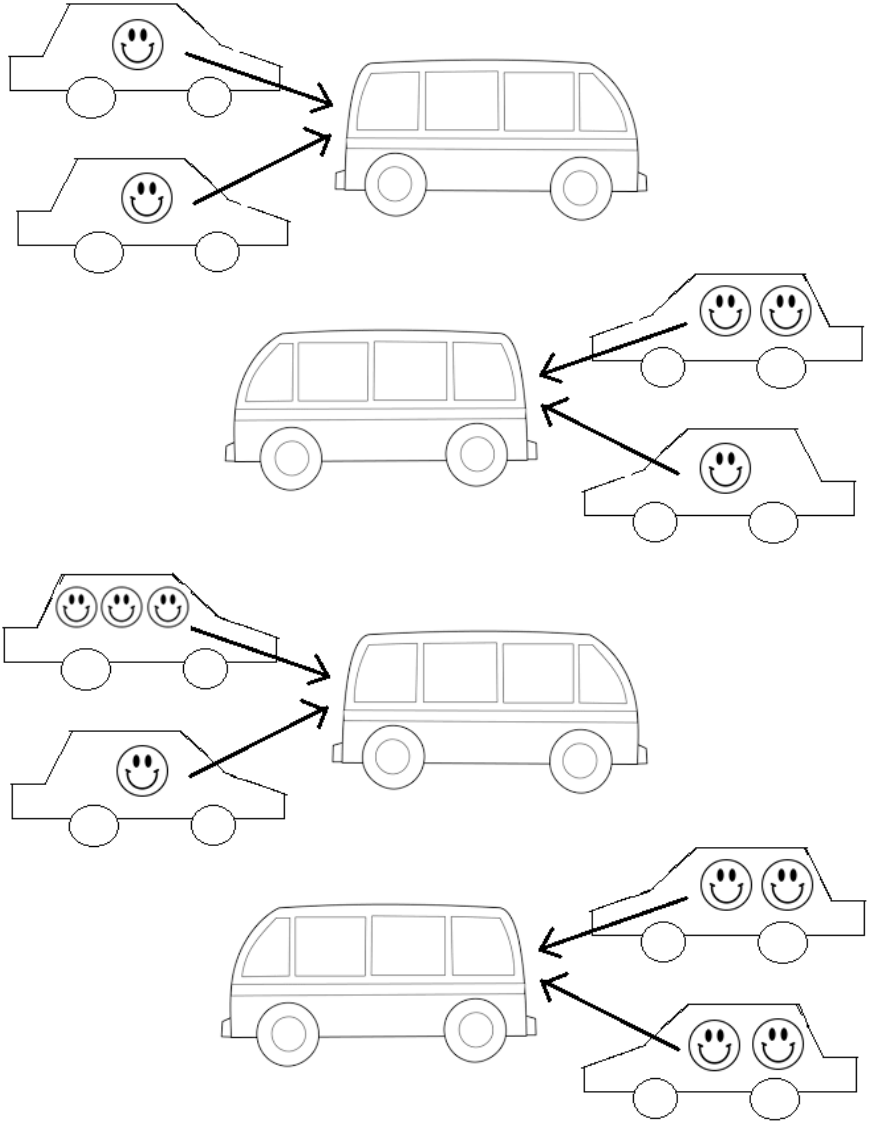

Draw the faces in the bus.

2 2 2 2 2 2 2 2 2 2 1

Combine the dots in one circle.

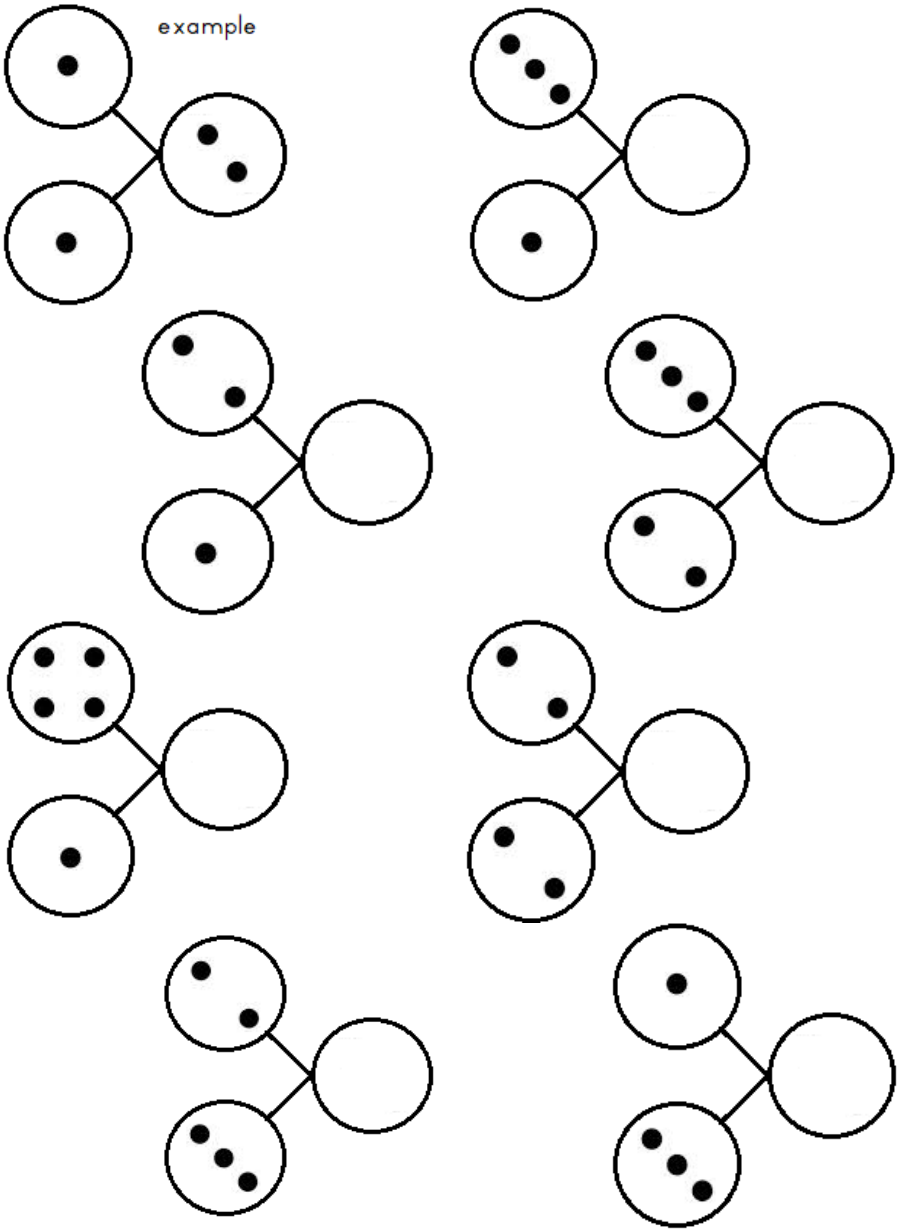

Share the food equally.

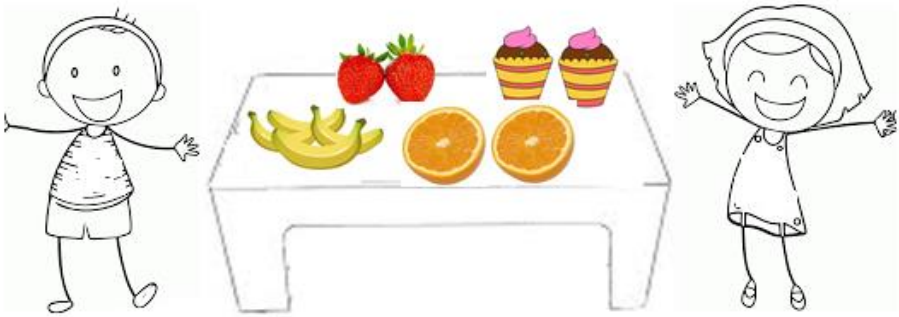

Share equally.

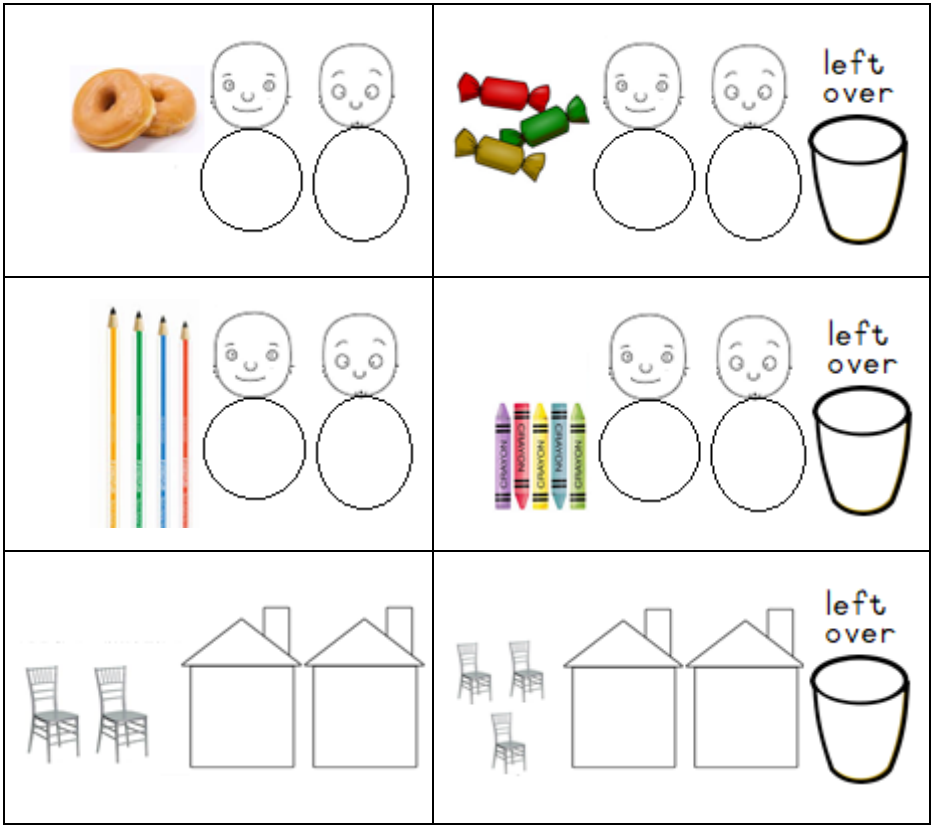

Draw the faces in the cars.

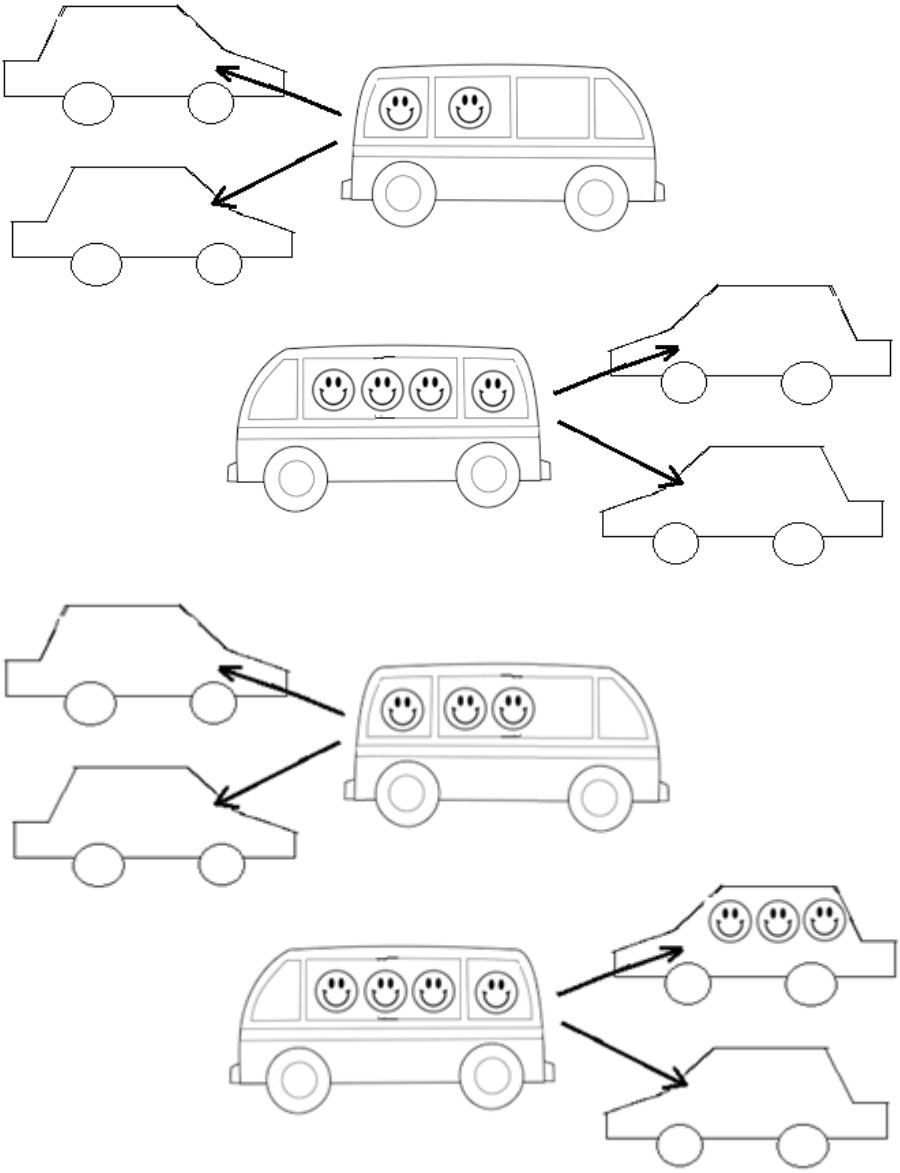

3